Count money – pounds

1 Match the coin or note to its value.

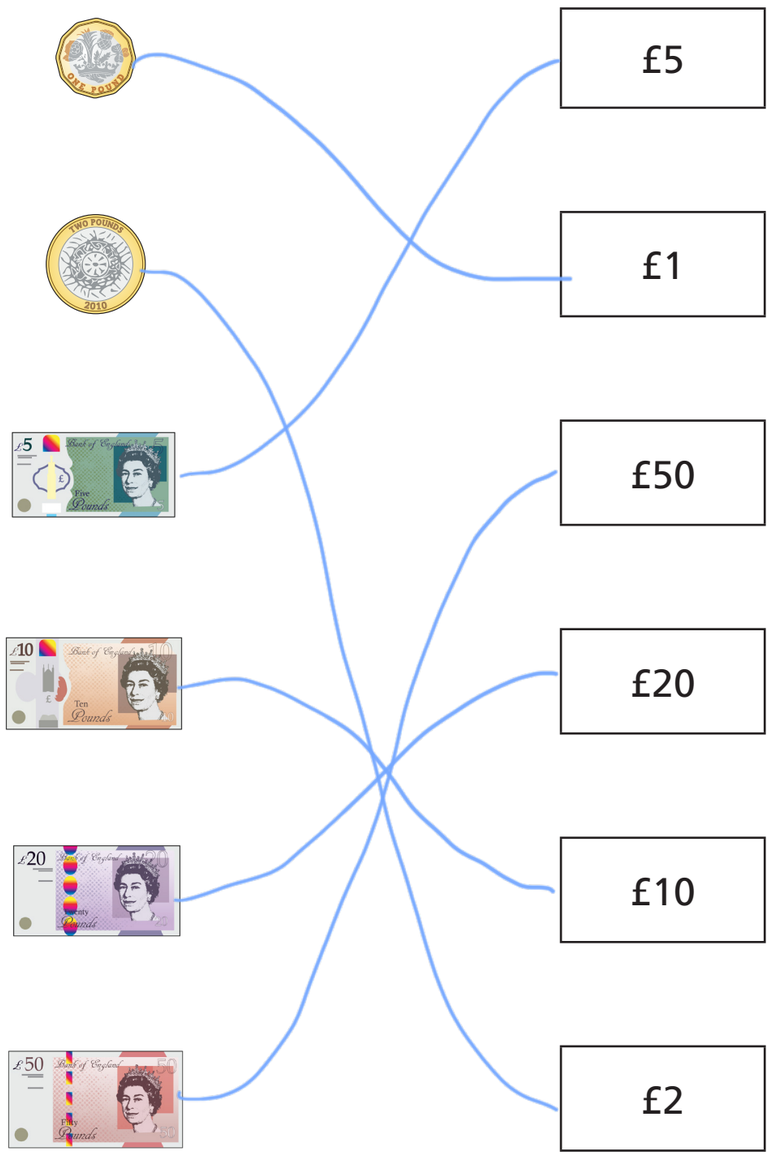

2 How much money is there?

a) 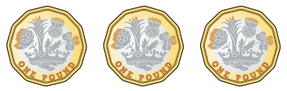 £3

b) 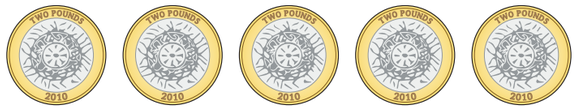 £10

c) 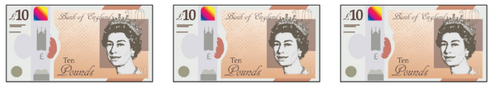 £30

d) 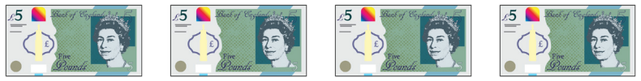 £20

e) 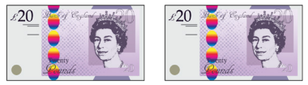 £40

3 How much money is there?

a) 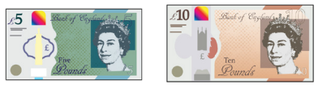 £15

b) 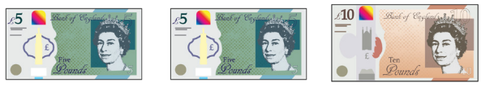 £20

c) 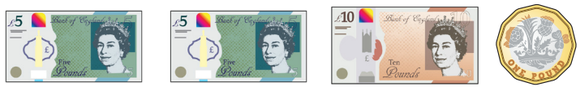 £21

© White Rose Maths 2019

4 Complete the bar models.

a)

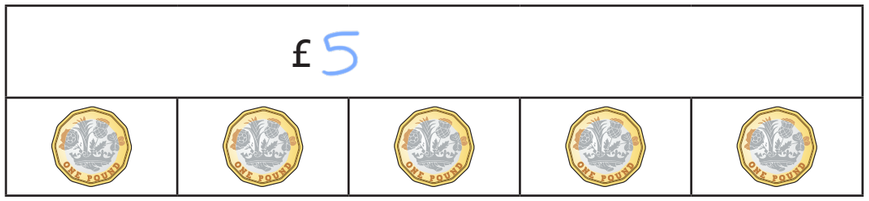

b)

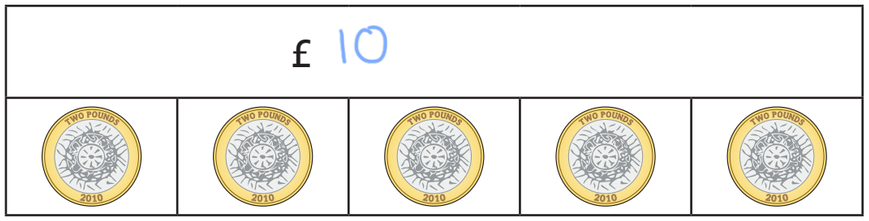

c)

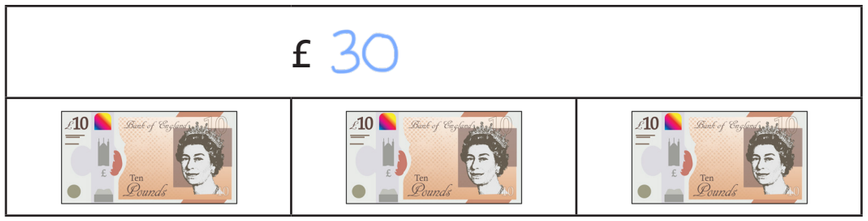

5 Write <, > or = to compare the money.

a) 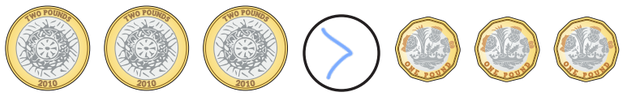

b) 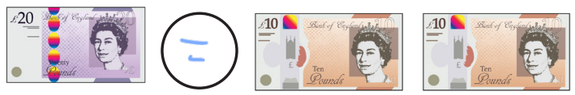

c) 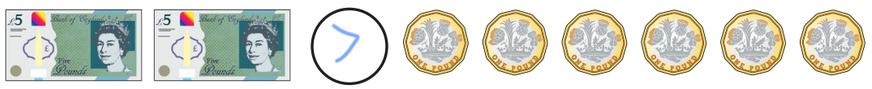

d) 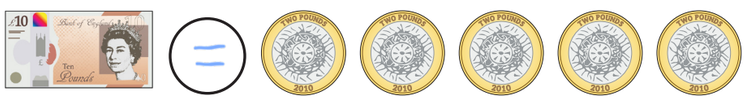

6 Dora has this money.

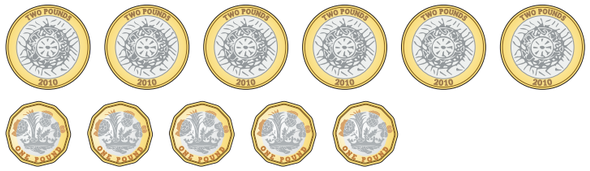

Ron has this money.

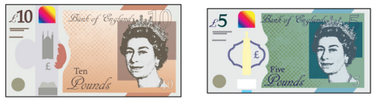

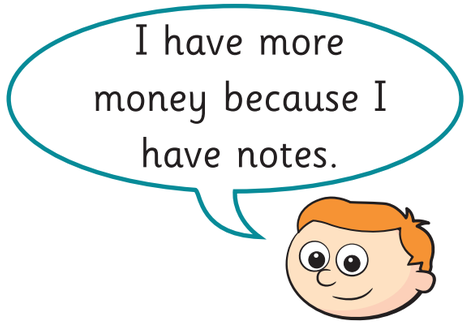

Is Ron correct? No

How do you know?

7 Mo has this money.

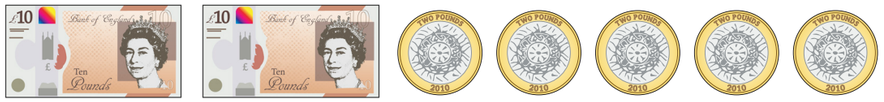

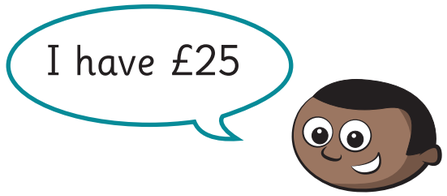

Do you agree with Mo?

Talk about it with a partner.

© White Rose Maths 2019