Traffic Survey Year 1

Make a tally chart to show how much traffic you see using the road.

cars 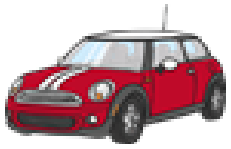	
buses 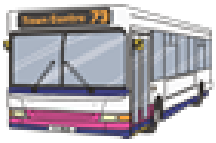	
vans 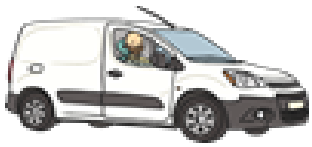	
lorries 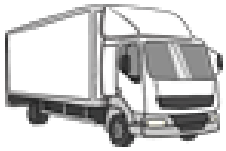	
motorcycles 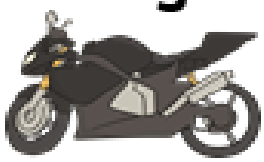	
bicycles 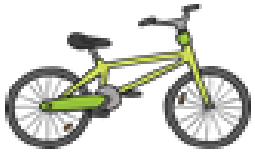	

We saw the most .....

and the least ..... .